Math and Writing

91 I	41 e	43 y	45 m	46 n	31 n	35 s	65 n
X 9	X5	X6	x7	x3	x6	x7	x5
.....	.....	.....	.....	.....	.....	.....	.....

37 c	28 h	24 a	63 a	84 d	78 o	93 w	98 y	93 t
x8	x8	x9	x3	x5	x4	x4	x2	x2
.....	.....	.....	.....	.....	.....	.....	.....	.....

NAME_____ DATE_____

There's two part to this worksheet. After you decode the letters you must rearrange them to make sense.

Make sure to use this stem..._____**the**_____**comes**_____**.**

___	___	___	___	___	___	___	___		___
296	224	819	315	186	205	196	420	312	372

____	____	____	____	____	____
325	245	189	138	186	216

If you enjoyed this free resource please rate!
Follow my page.

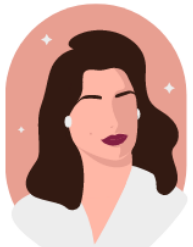

THE SPANGLISH
Mom

Drag & Drop Worksheet

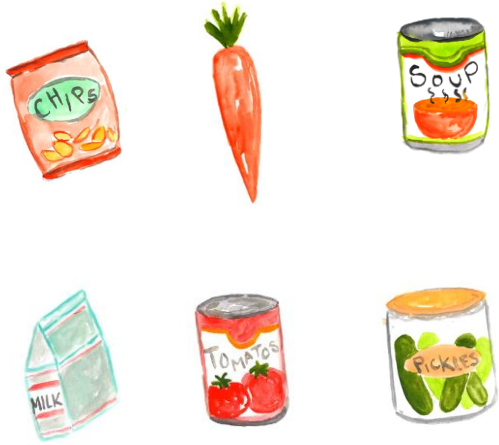

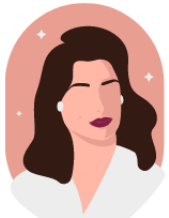

Drag the item next to the word on the grocery list.

Grocery List:

1. Soup

2. Pickles

3. Carrot

4. Milk

THE SPANGLISH Mom

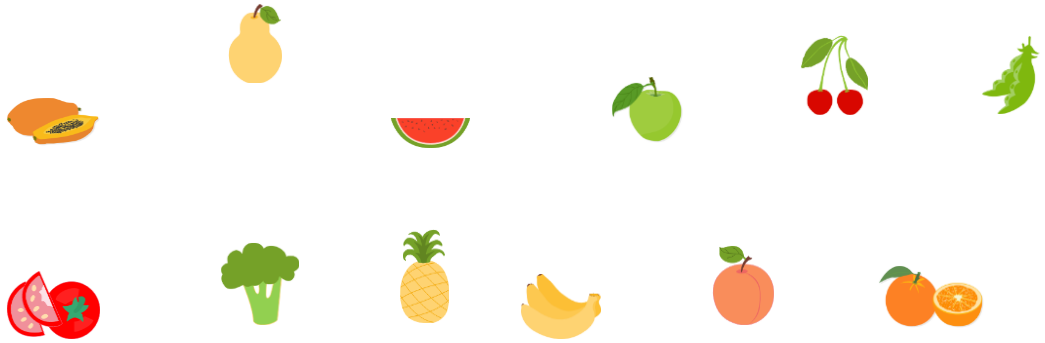

Move the fruits and vegetables to the appropriate column.

Red	Yellow	Orange	Green

THE SPANGLISH Mom

Write a Grocery List Including All the Items Below

1.
2.
3.
4.
5.
6.
7.
8.
9.

Think of another item that can come in a can

10.

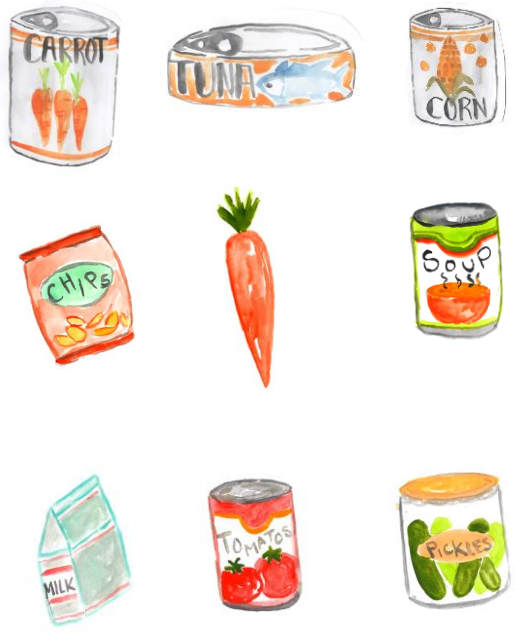

THE SPANGLISH Mom

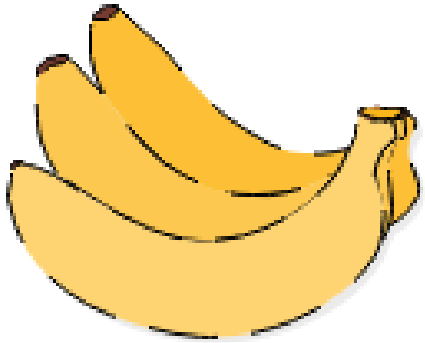

Draw 5 bananas and 6 pears.

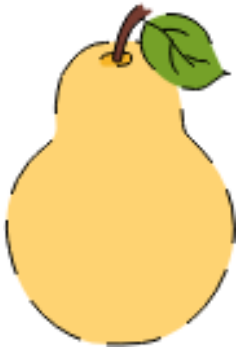

Drawing Activity

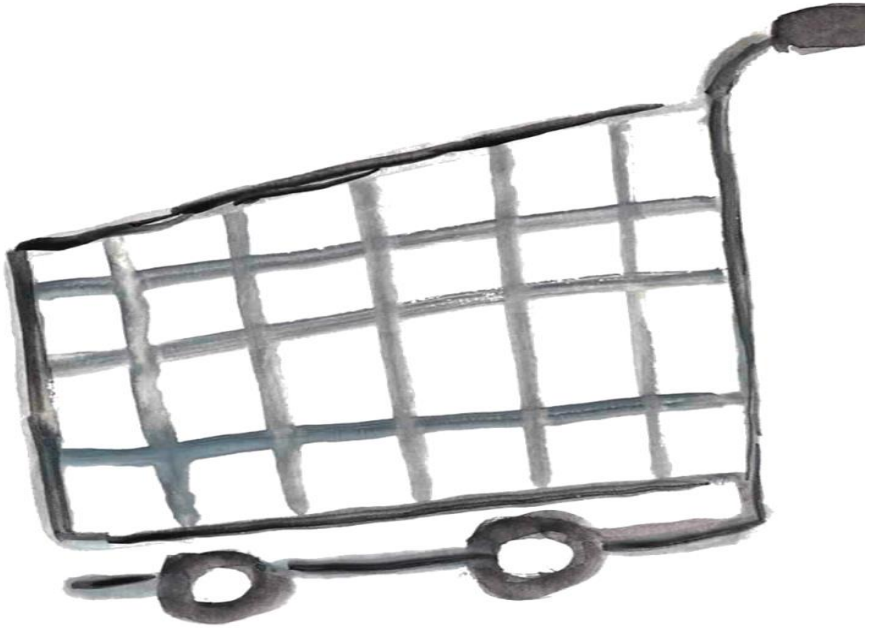

Fill the cart with your favorite items.

How much do you think you would have to pay for all your items?

THE SPANGLISH Mom

Let’s go Shopping

Shopping List

- [ ] Tooth Paste
- [ ] Bacon
- [ ] Yogurt
- [ ] Watermelon
- [ ] Lemon
- [ ] Fish

Shopping List

- [ ] Donut
- [ ] Pineapple
- [ ] Strawberry
- [ ] Pear
- [ ] Bakery
- [ ] Jam

Shopping List

- [ ] Pomegranate
- [ ] Toy
- [ ] Toilet Paper
- [ ] Cookies
- [ ] Eggplant
- [ ] Bread

Shopping List

- [ ] Apple
- [ ] Pepper
- [ ] Eggs
- [ ] Pizza
- [ ] Broccoli
- [ ] Ketchup

Paste items into the cart. There is a cart for every Shopping List.

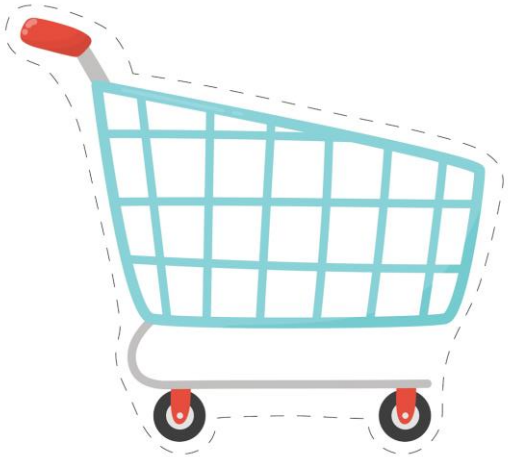

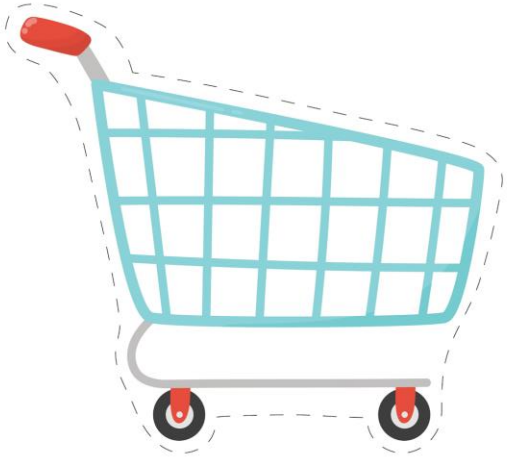

THE SPANGLISH Mom

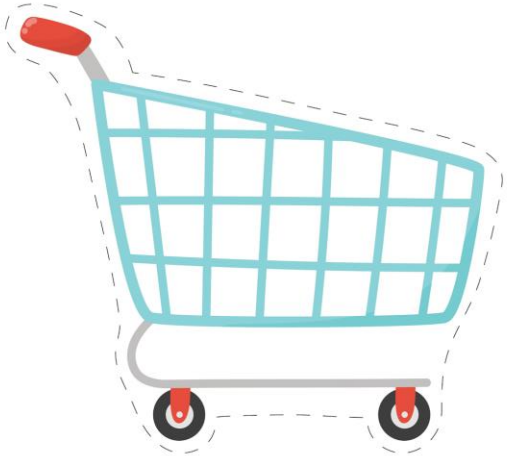

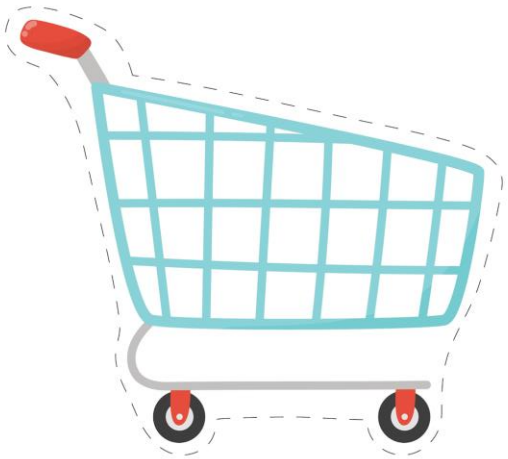

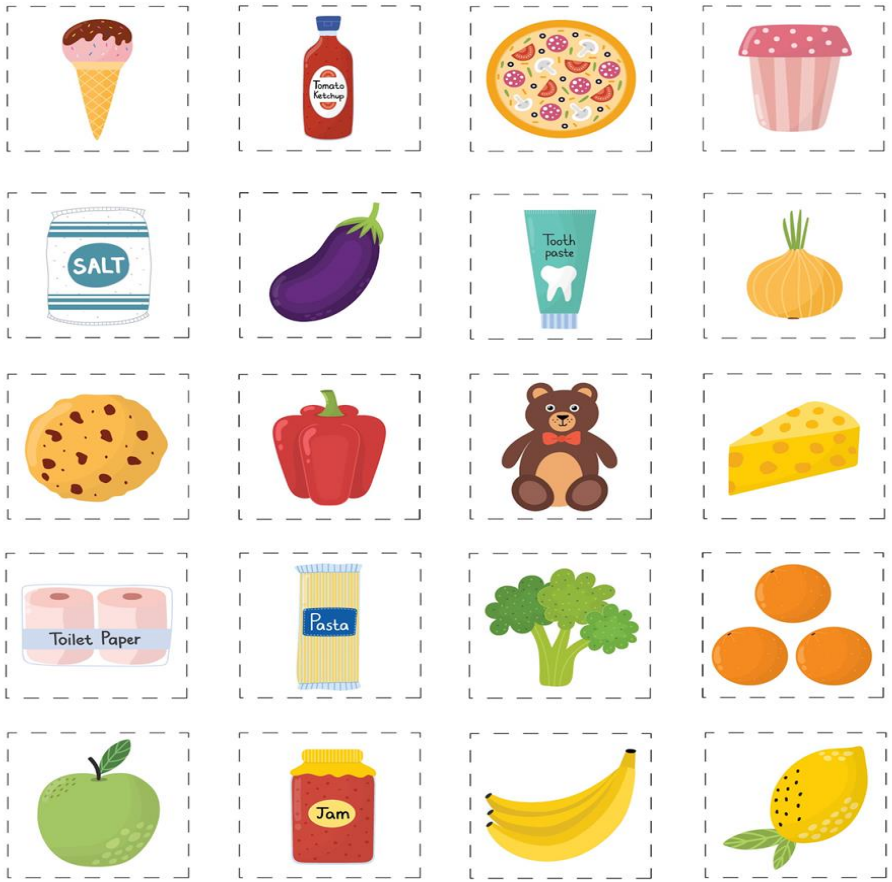

You can use these items or find them online.

Please cut these elements
and use them in the shopping game

Write the total for all the items purchased.
Then, draw the amount of money you would use to pay.
*Use the least amount of bills and coins.

Bread	$3.50
Broccoli	$1.00
Tomato	$0.75
Box of Pasta	$1.25

Total

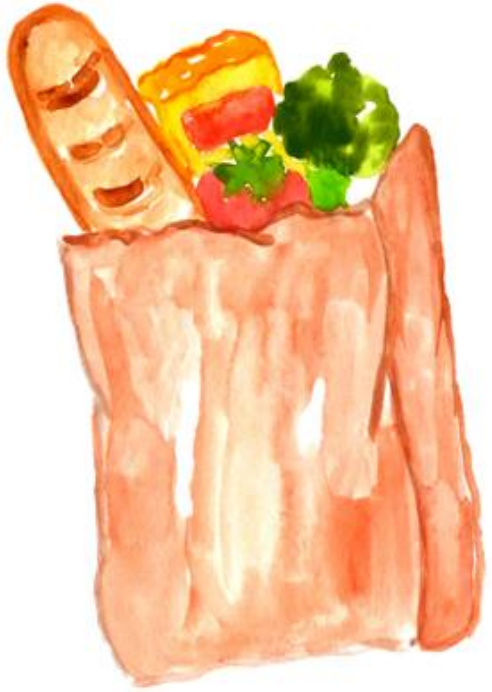

Your grocery bag is full!
It is time to pay!

Math

Write the answer in the blank.

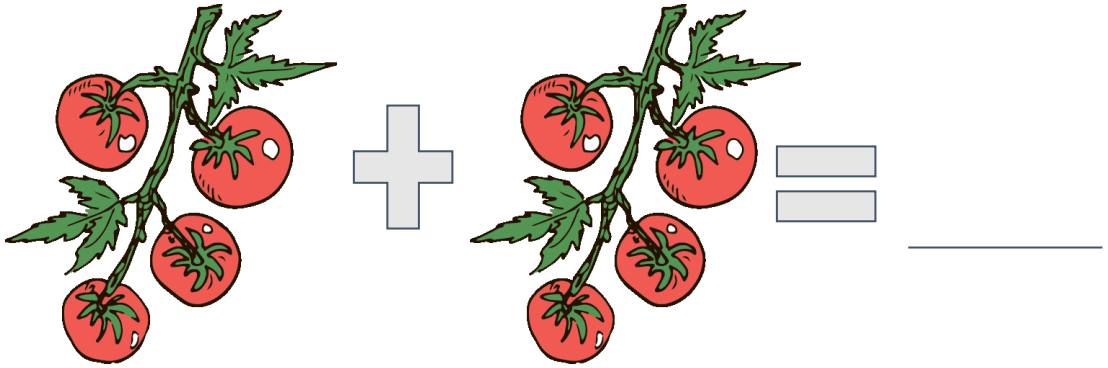

_____

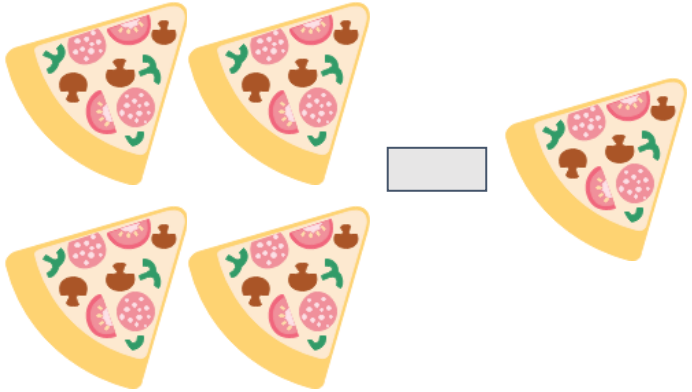

_____

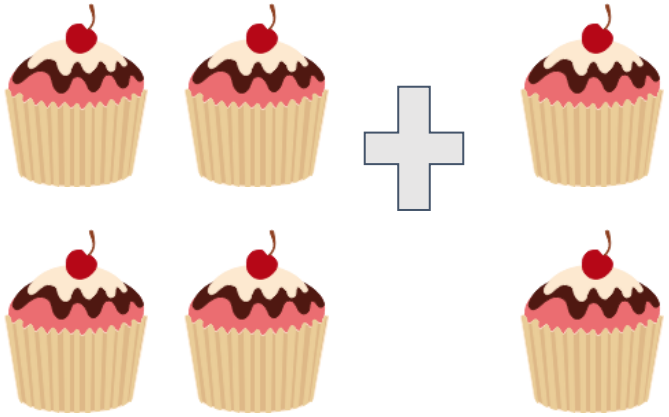

_____

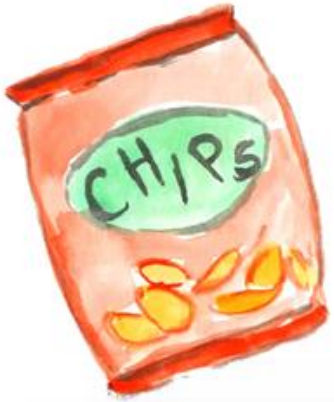

If you could create your own flavor of chips, what would it be? Draw a bag & design it below

Color the Healthy Foods

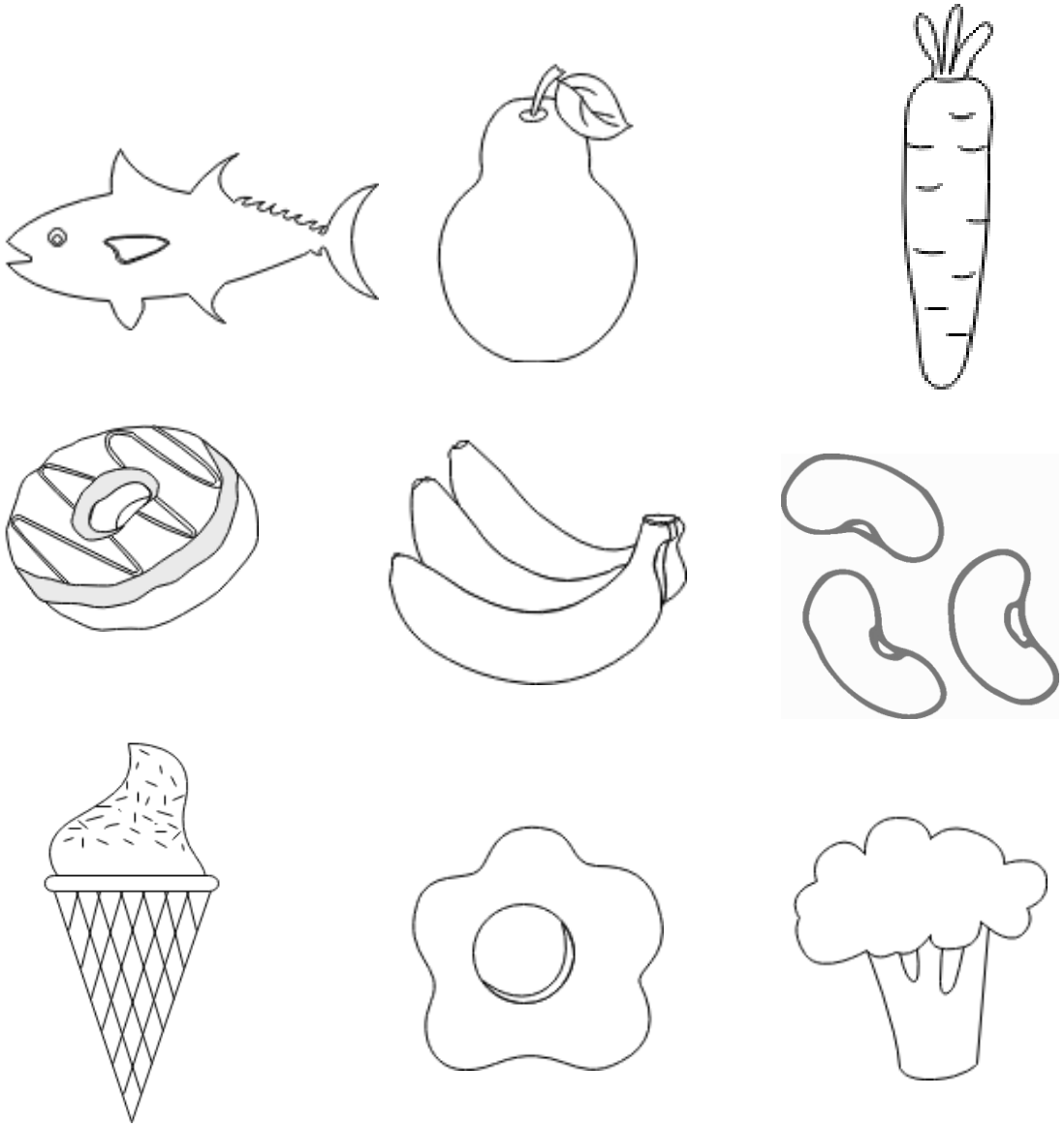

Symmetry

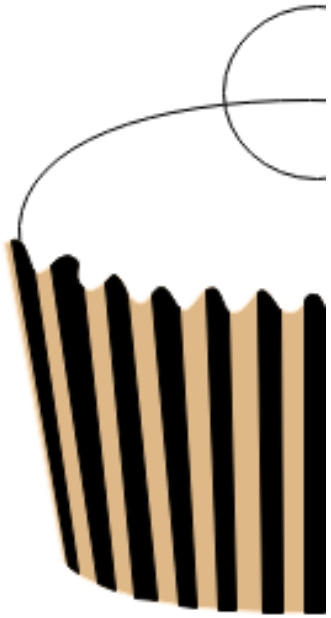

Draw the other half of the cupcake.

Decorate the cupcake

Math Problem

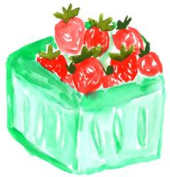

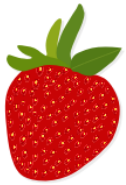

Each box of strawberries contains 8 strawberries.

Susie wants to share strawberries with her family. There are four family members. How many strawberries does each person get?

Draw the number of strawberries they will each eat.

Matching

Draw a line to match the food with the number

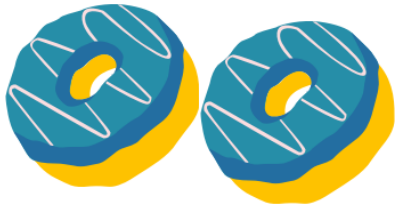

1

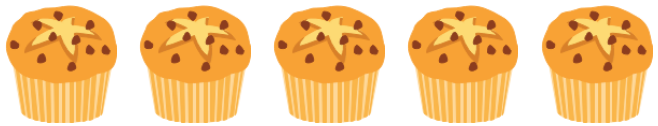

2

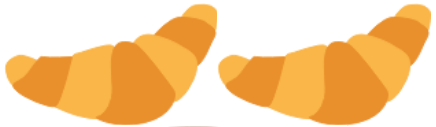

3

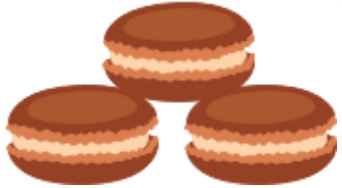

4

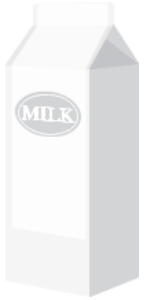

5

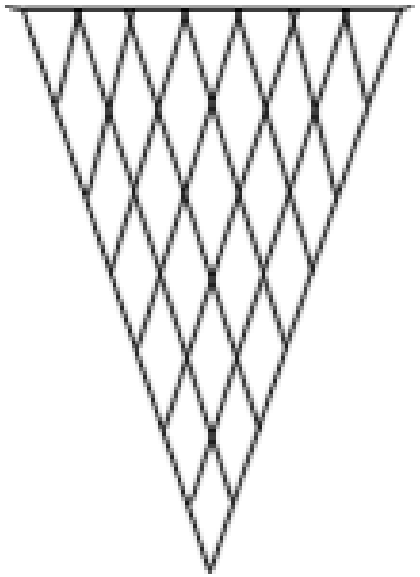

Dibuja el helado/
Draw the ice
cream cone

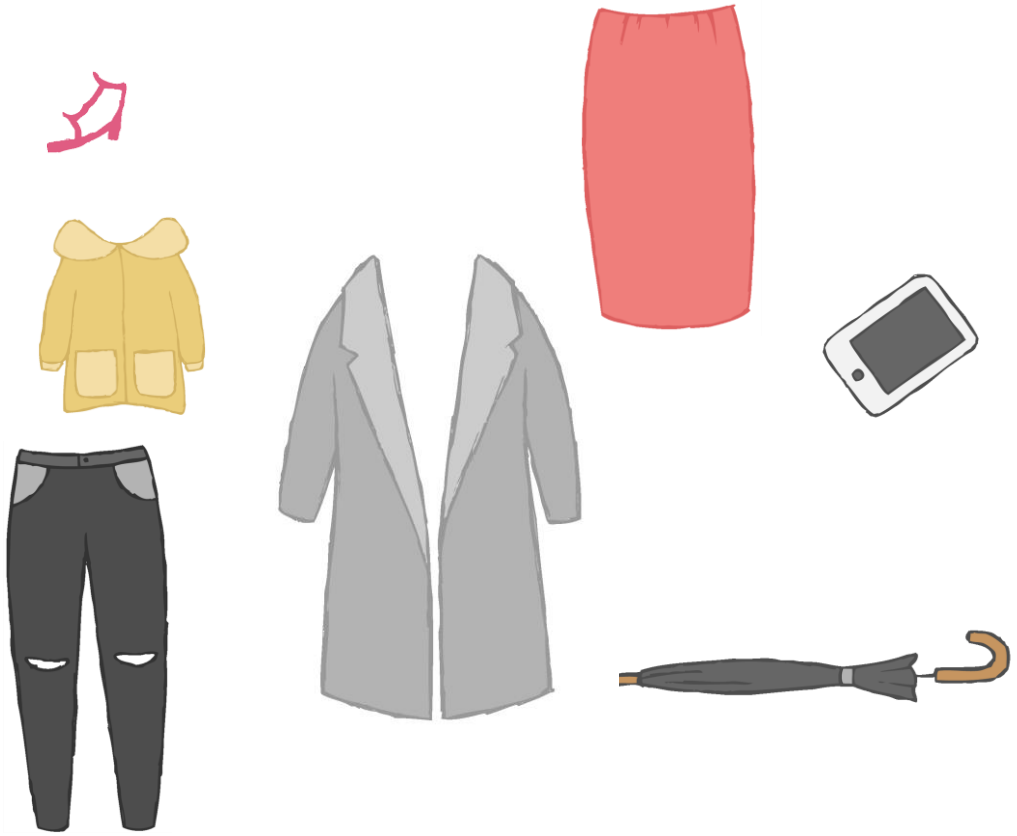

It’s raining outside!
What should I
wear?
And what should I
have with me?

Name_____Date_____

36 e	99 n	77 n	36 g	48 j	96 g	81 L	45 n	51 s	92 L	92 B	44 i
x8	x5	x5	x4	x4	x6	x8	x6	x7	x4	x7	x4
.....	.....	.....	.....	.....	.....	.....	.....	.....	.....	.....	.....

77 L	84 i	37 B	66 e	59 L	30 L	73 e	36 e	70 L	41 s	42 e	
x7	x9	x9	x3	x4	x4	x9	x8	x1	x3	x3	
.....	.....	.....	.....	.....	.....	.....	.....	.....	.....	.....	

____ 192	____ 756	____ 270	____ 576	____ 70	____ 198	____ 644	____ 657	____ 236	____ 120	____ 123

192	294	485	576	144	539	126	333	288	70
____	____	____	____	____	____	____	____	____	____

____ 70 ____ 357

Decode the secret message my multiplying

Counting...

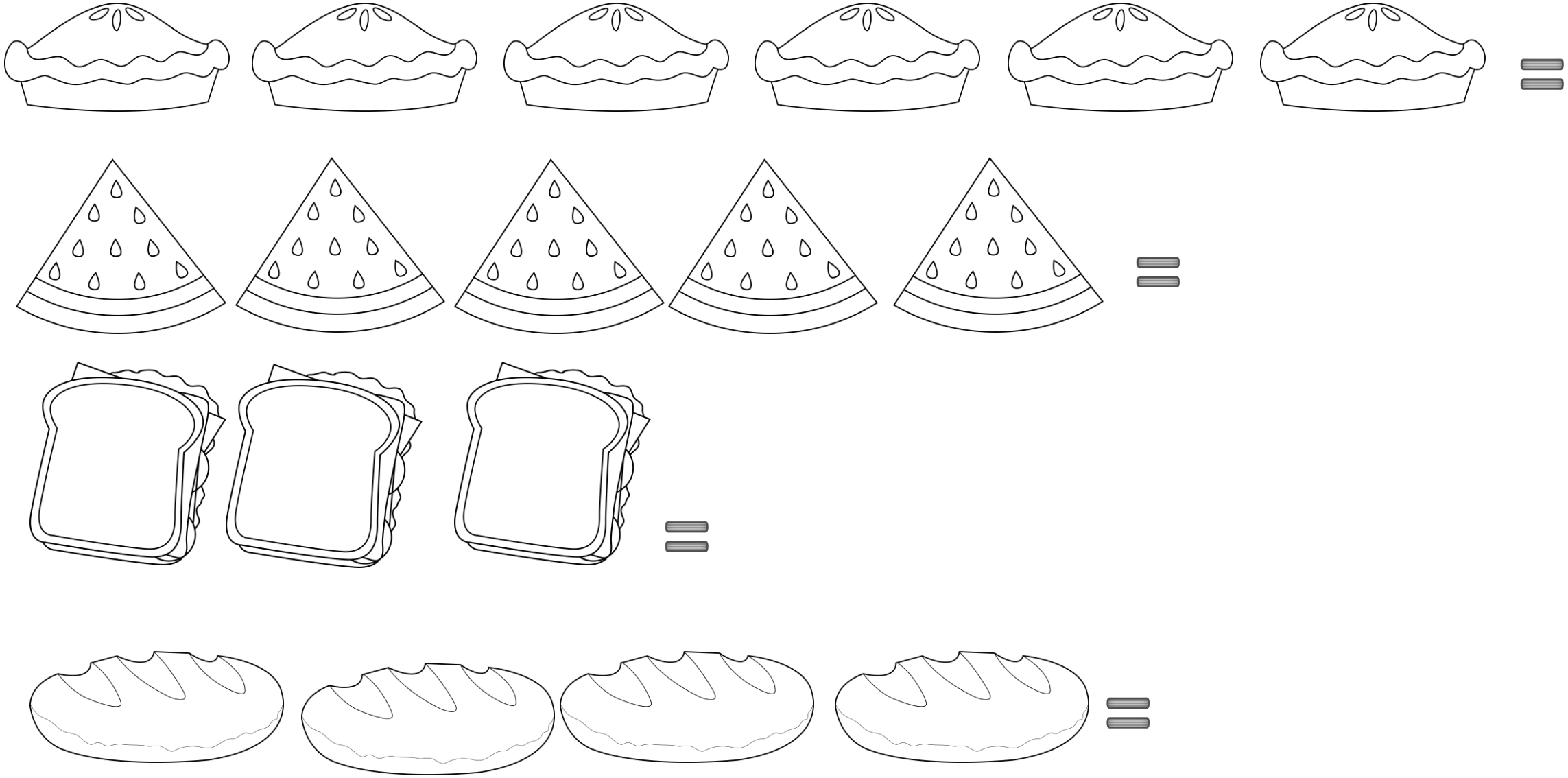

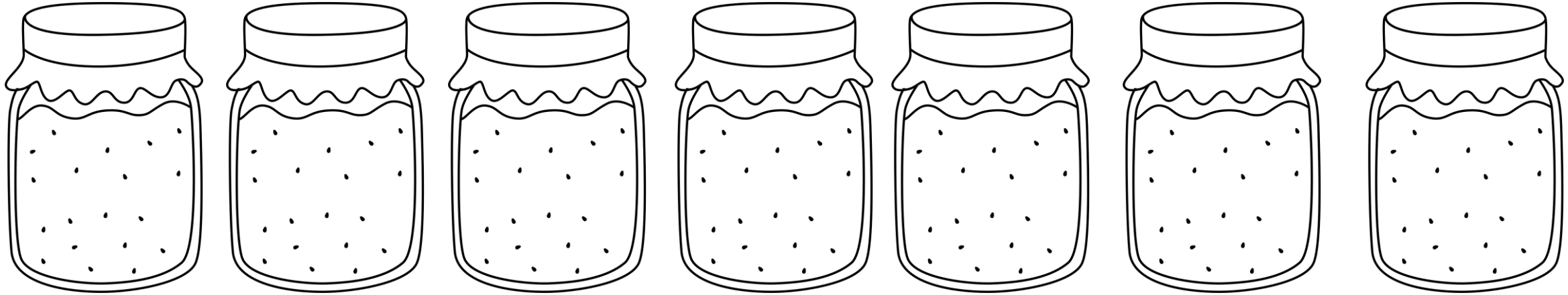

How many jars are there? Create a pattern by coloring the first jar pink, the second jar purple, the third red, the fourth blue, and the fifth purple, and the sixth pink.

What color will the 7th jar be?

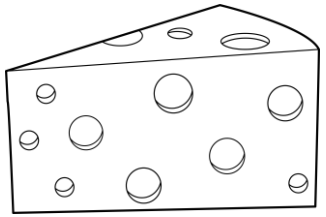

How many apples? Create a pattern by coloring the first apple yellow, the second blue, the third purple, the fourth yellow and the fifth blue. What color would the sixth apple be?

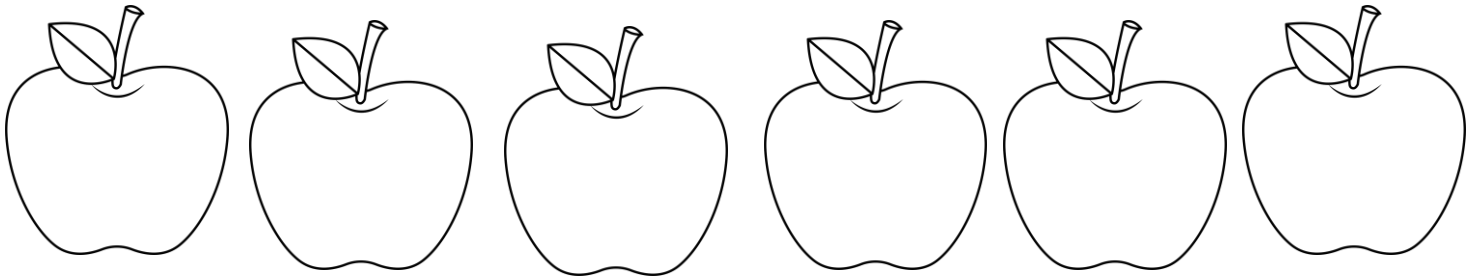

How many holes in this cheese? What is the difference between whole and hole?

Read, Count and Draw

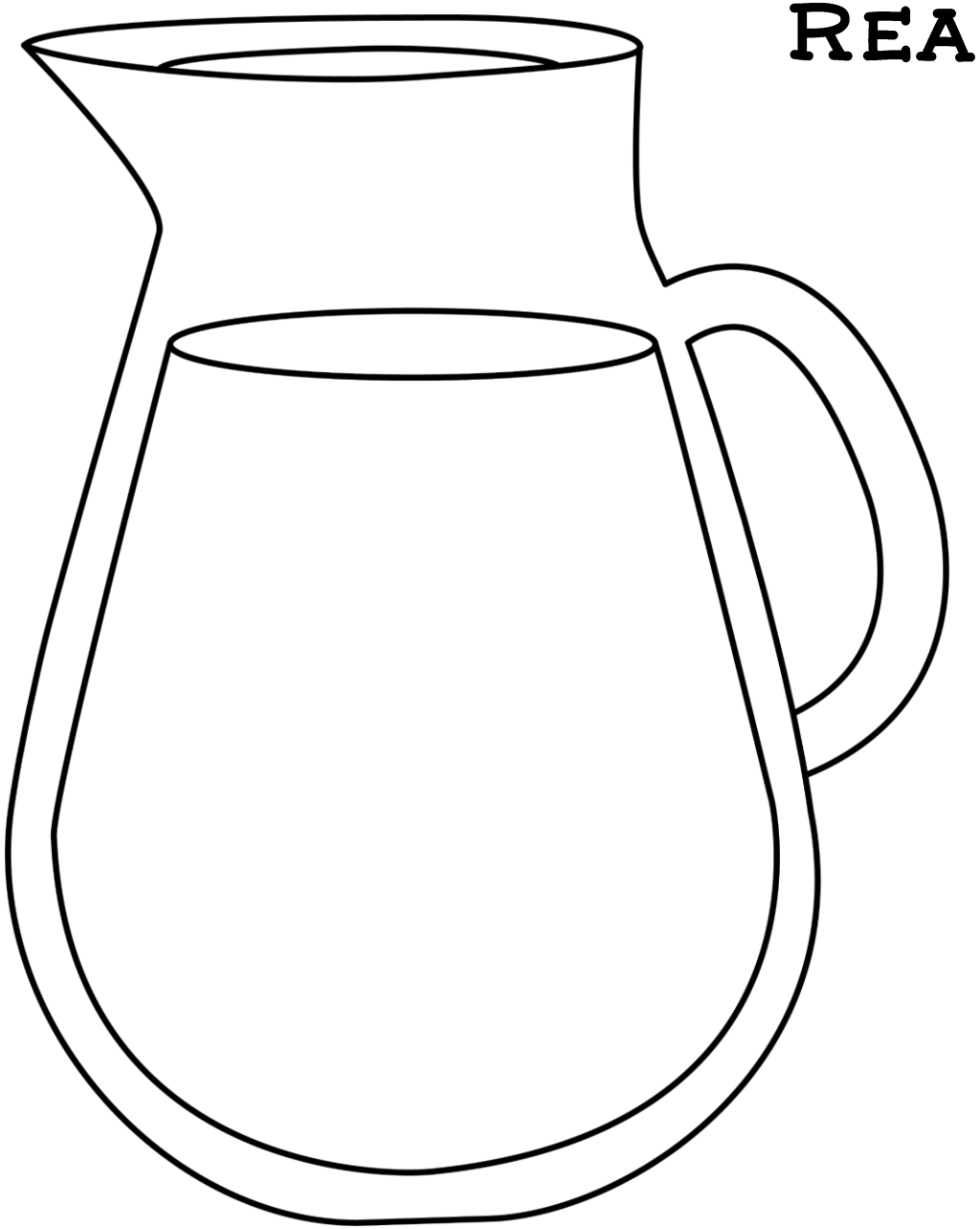

Inside the jar draw: A 13 ice cubes, and a green liquid. Your lemonade also has 5 pieces of lime and 8 pieces of cucumbers.

Read, Count and Draw

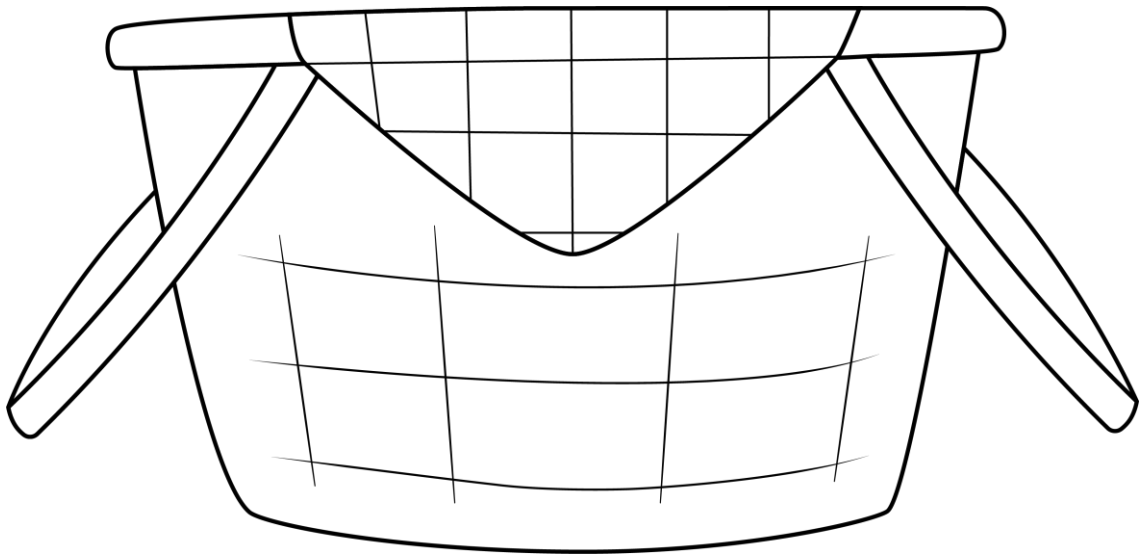

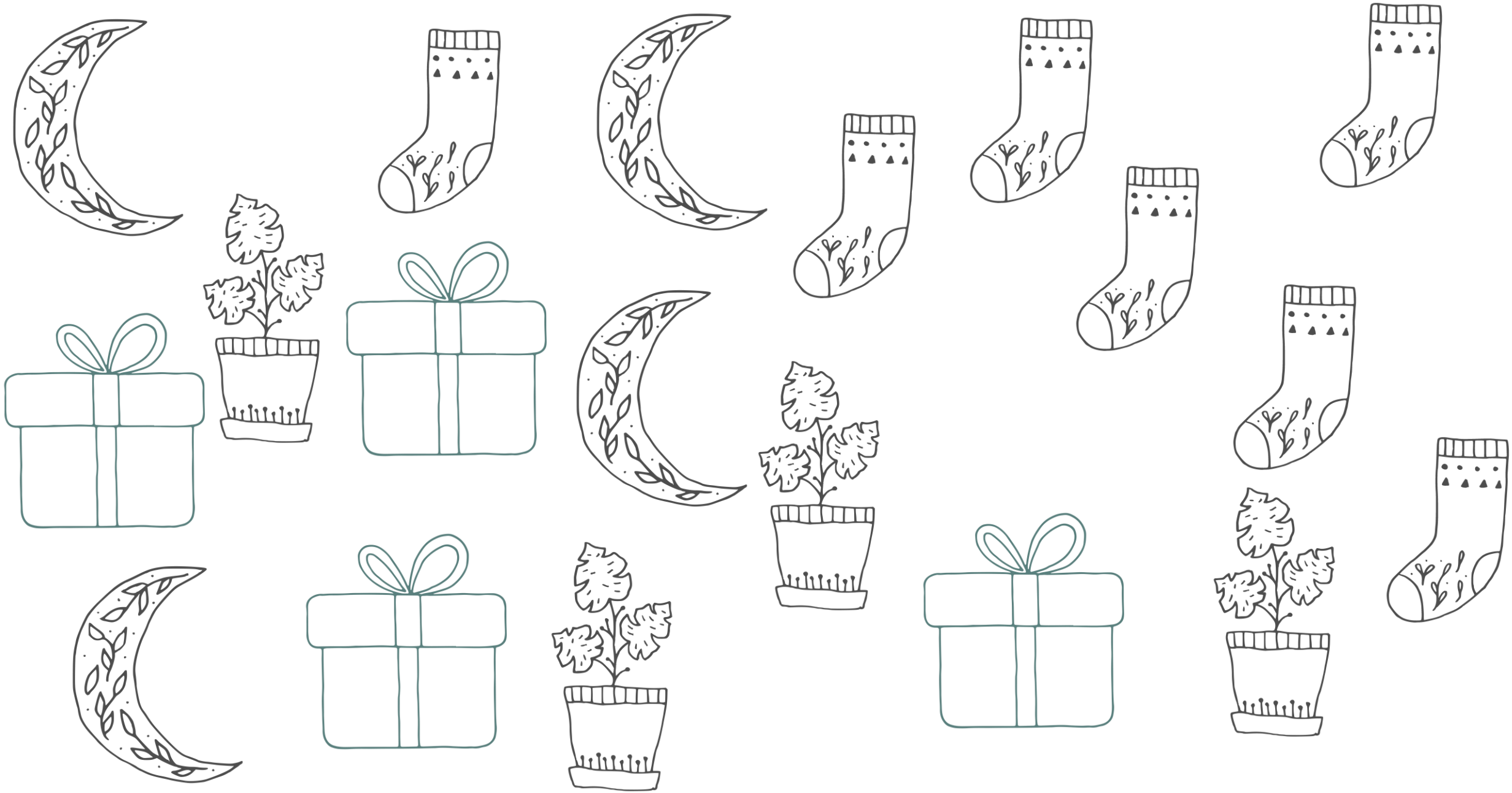

Inside your picnic basket draw: two plates, two forks, one knife, one pitcher, 5 pieces of chocolate and color the basket brown.

How many of each did you see?

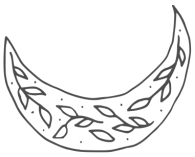	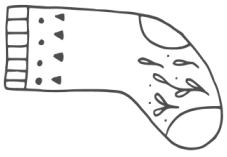	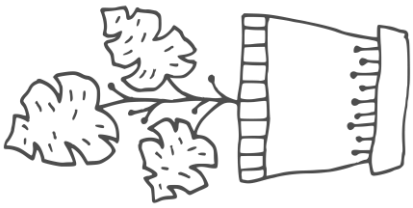	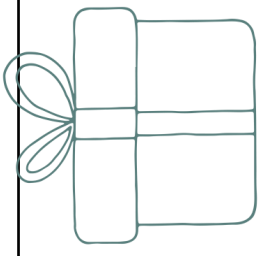	

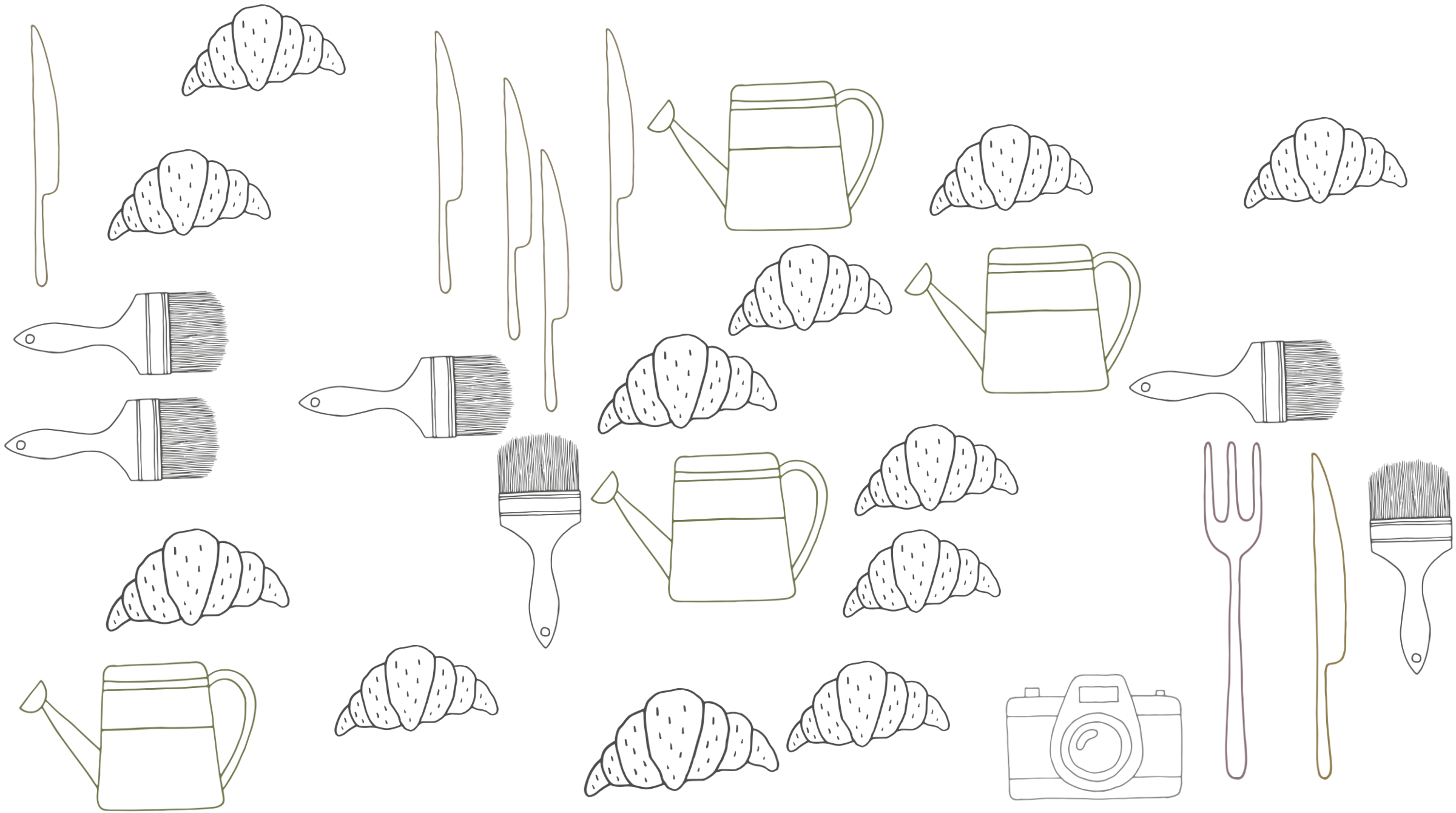

How many of each did you see?

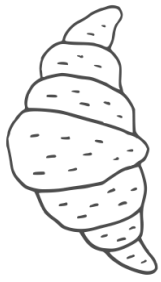	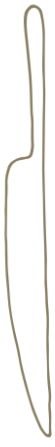	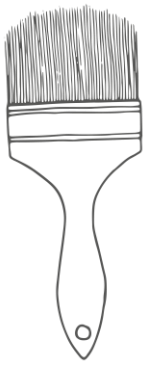	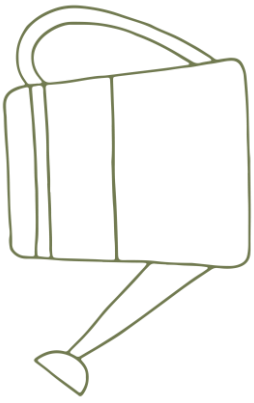	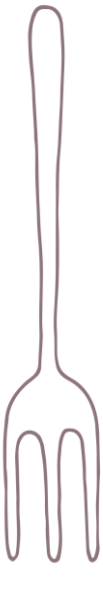	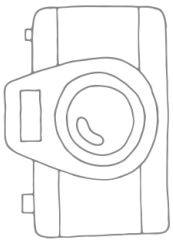

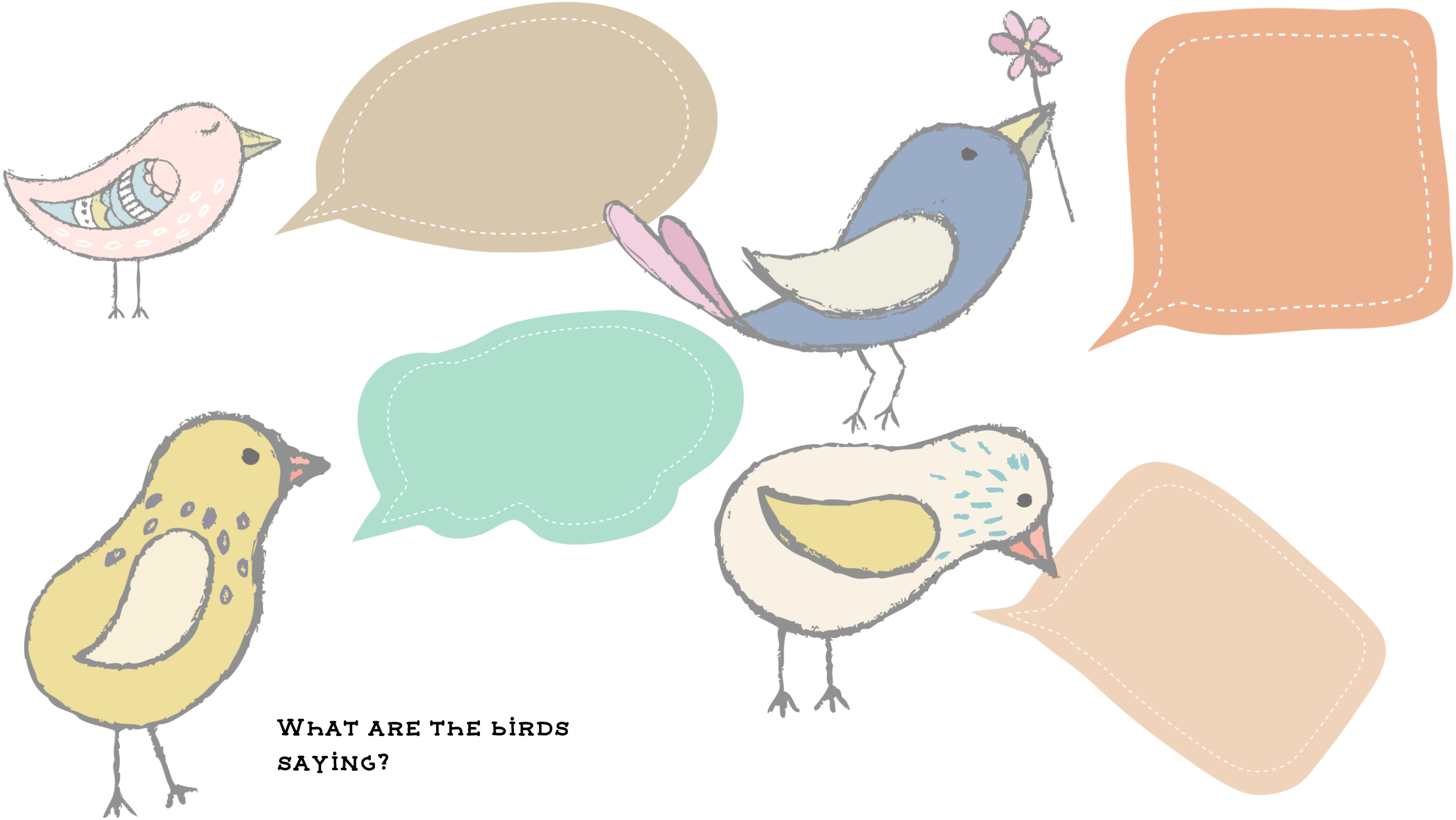

What are the birds saying?

Counting...

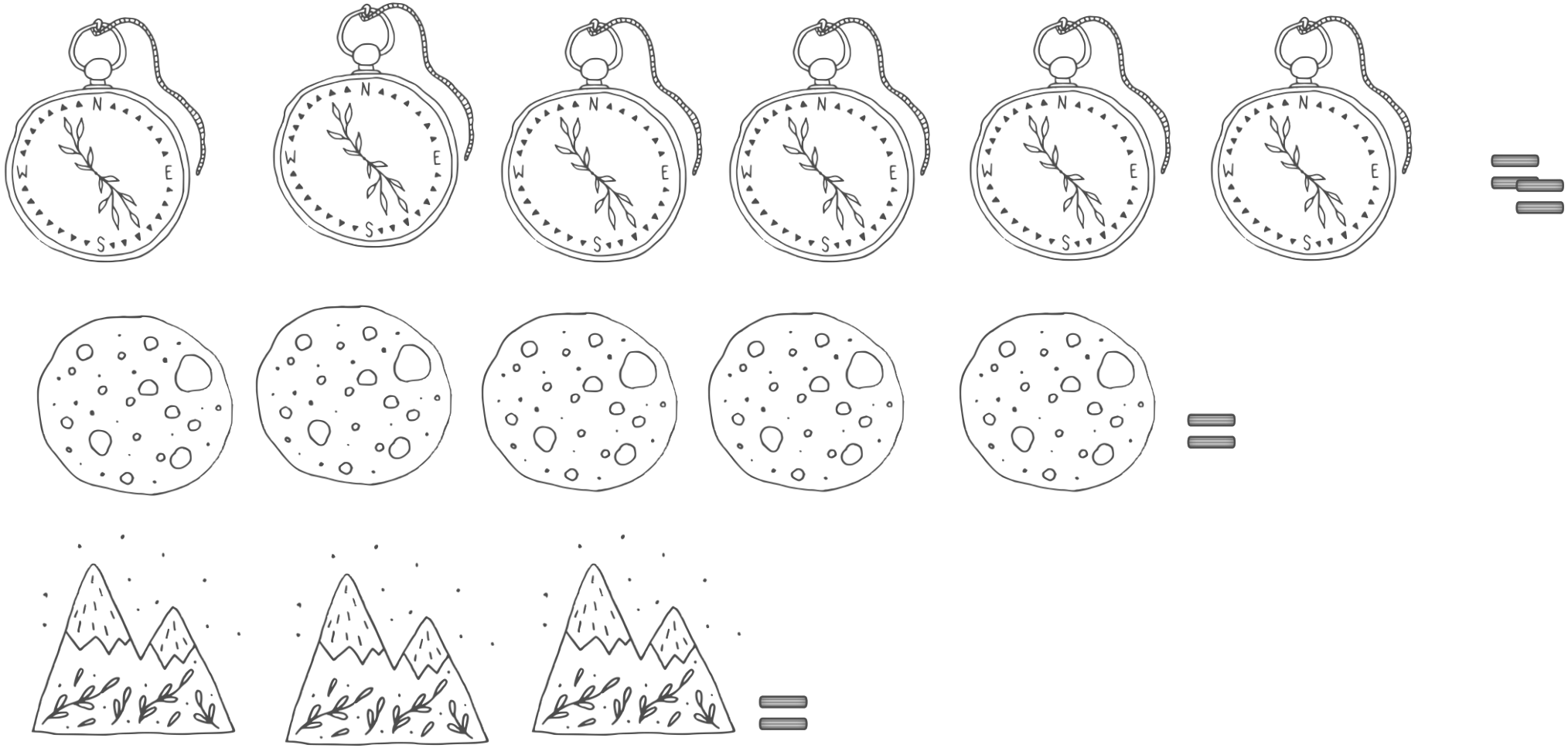

https://www.teacherspayteachers.com/thespanglishmom

Thespanglishmom.com

Descendencialatina.com

Etsy.com/shop/thespanglishmom

THE SPANGLISH

Mom